fractions4kids.com

Subtraction bubbles

Cross out the number of circles to solve the equations.

5 - 3 = _____	
3 - 1 = _____	
4 - 3 = _____	
3 - 2 = _____	
5 - 3 = _____	
4 - 1 = _____	