Addition Expressions

Write addition problems based on the pictures in the box on the left.

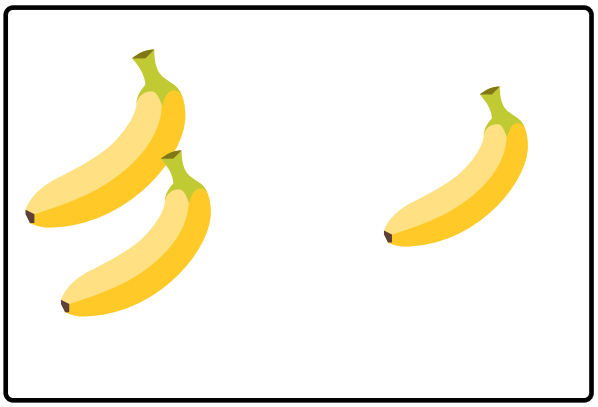

☐ + ☐ = ☐

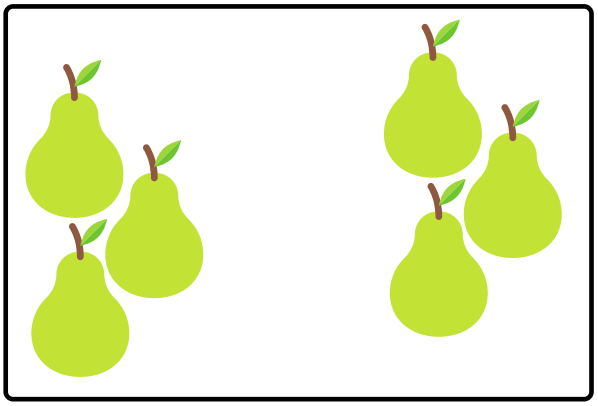

☐ + ☐ = ☐

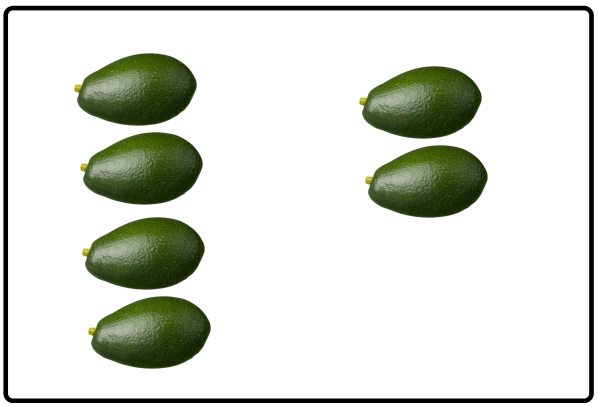

☐ + ☐ = ☐