Fraction in a group

Name _____ Date _____

1.

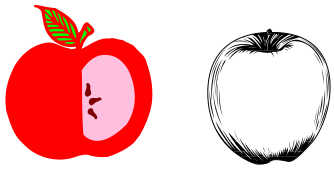

What fraction of the apples are red ?

_____

2.

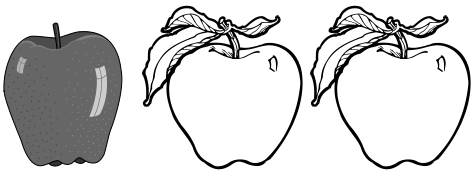

What fraction of the apples are white ?

_____

3.

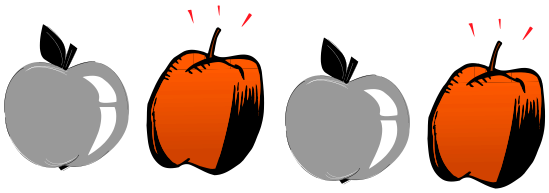

What fraction of the apples are grey ?

_____

4.

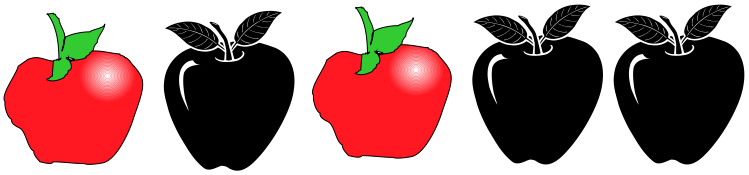

What fraction of the apples are black ?

_____

5.

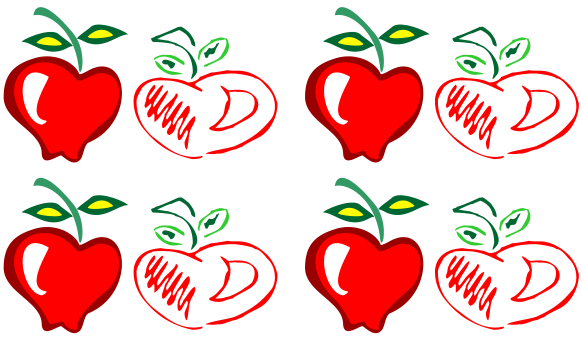

What fraction of the apples are white ?

_____

6.

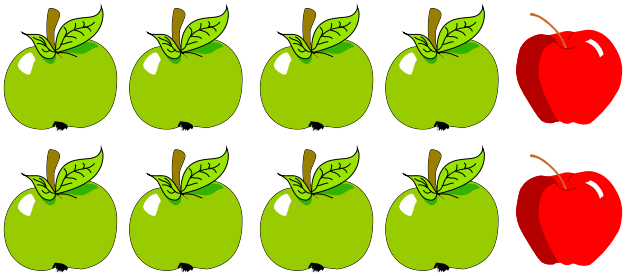

What fraction of the apples are green ?

_____

7.

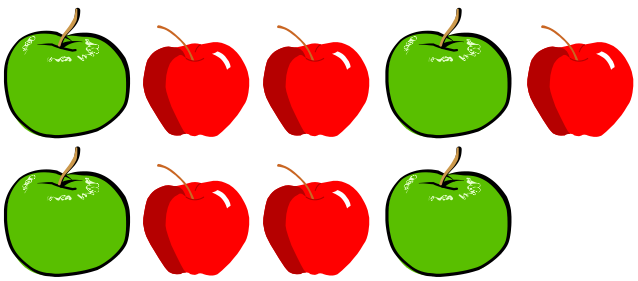

What fraction of the apples are red ?

_____

8.

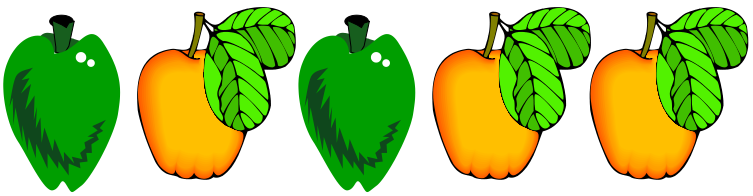

What fraction of the apples are green ?

_____